ARKANSAS TRAVELER

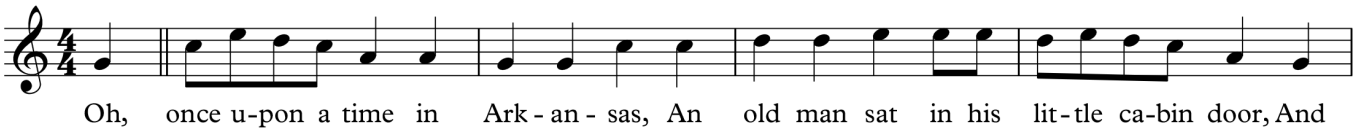

1. What key is the song in? _____

2. What note do you play when playing "time"? _____

3. What types of notes do you play when playing "u - pon"? _____

4. What types of notes do you play when playing "old man sat"? _____

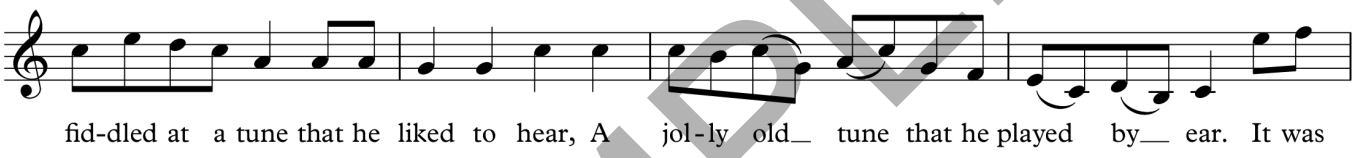

5. What note do you play when you play "- dled" in the first measure? _____

6. What note do you play when playing "hear"? _____

7. What note do you play when playing "that" in the third measure? _____

8. What notes do you play when playing "by"? _____

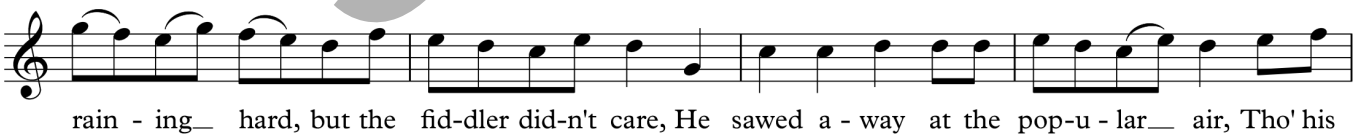

9. What type of note do you play when playing "hard"? _____

10. What note do you play when playing "care"? _____

11. What type of note do you play when playing "at" and "the"? _____

12. What notes do you play when playing "- lar"? _____

SAMPLE

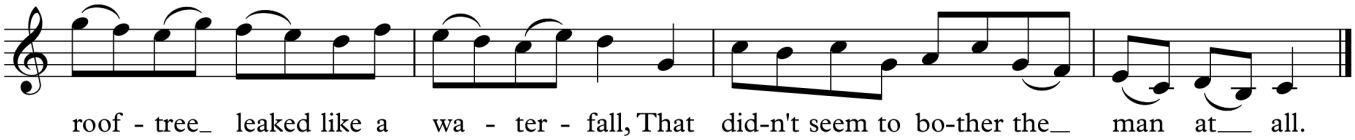

13. How many notes do you play in the first measure above? _____

14. What note do you play when playing “all”? _____

15. Are there any sharps or flats in this song? _____

16. How many quarter notes are on this line of music? _____

SAMPLE

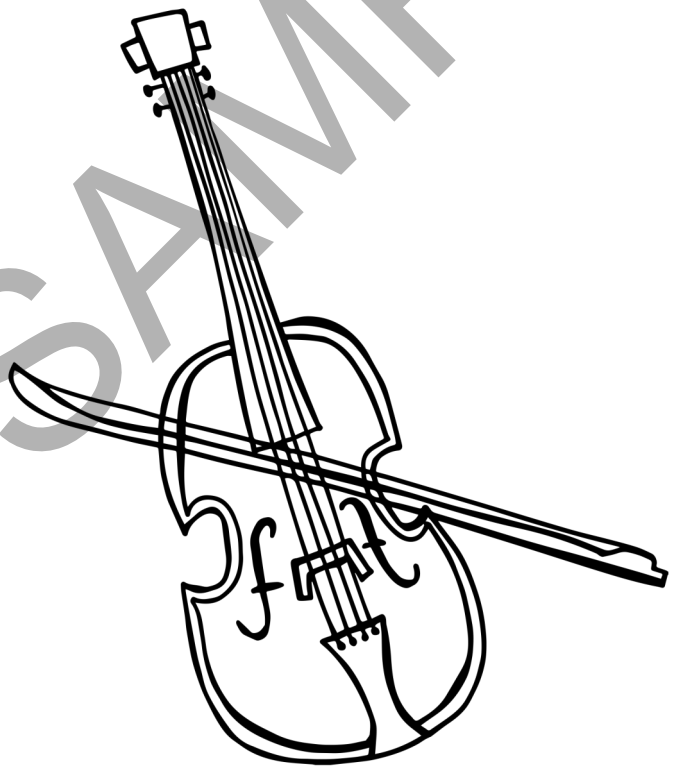

AULD LANG SYNE

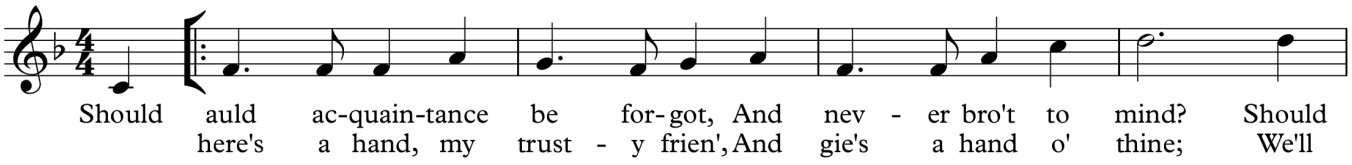

1. What key is the song in? _____

2. What is the time signature of the song? _____

3. With this time signature, how many beats are in a measure? _____

4.

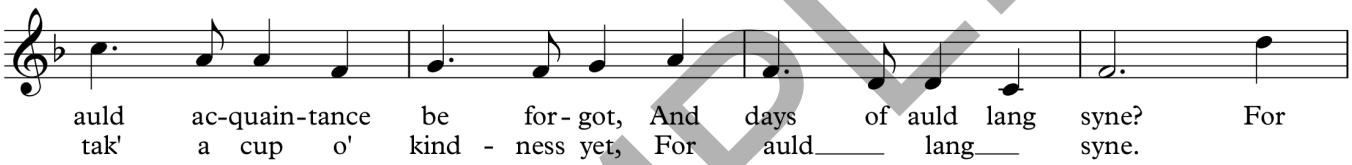

How many flats are shown on the staff? _____

5. How many times is there a "G" note in this line of music? _____

6. How many beats does the first note in the first measure above get? _____

7. How many beats does the first note in the fourth measure above get? _____

8. How many beats does a half note get in this song? _____

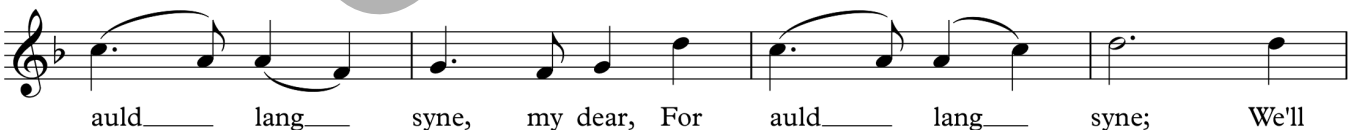

9. Which measure in this line of music is the only one that does not have any eighth notes? _____

10. What note is played for two of the eighth notes in this line of music? _____

11. What notes are played when playing "lang" the first time? _____

12. What note is played for all four beats of the last measure? _____

SAMPLE

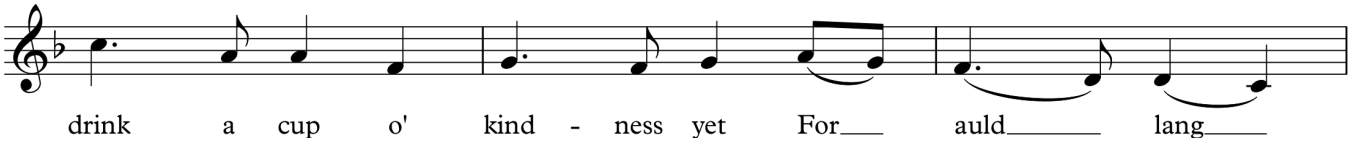

13. How many beats does the second note in the first measure above get? _____

14. What type of note is played when playing "-ness"? _____

15.

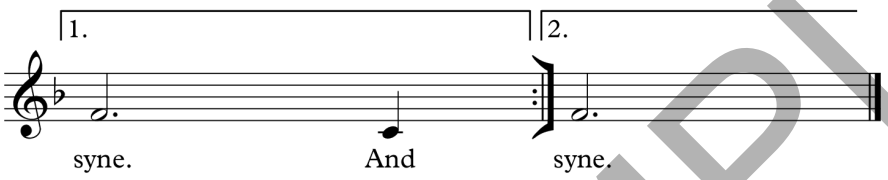

What two notes are played when playing "auld"? _____

16. What two notes are played when playing "lang"? _____

17. What note is played when playing "syne"? _____

18. What is indicated by the double bar lines and dots? _____

19. What is indicated by the marking above the staff showing a "1" and a "2"? _____

_____

20. How many beats does the note for the second "syne" get? _____

SAMPLE

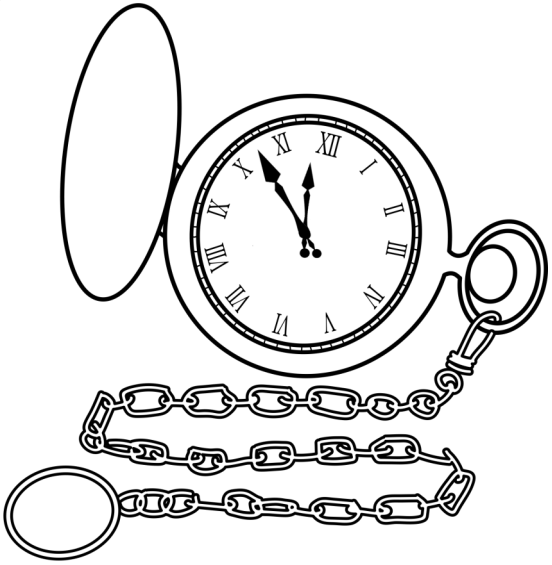